Activitate matematică – Corespondența între număr și cantitate

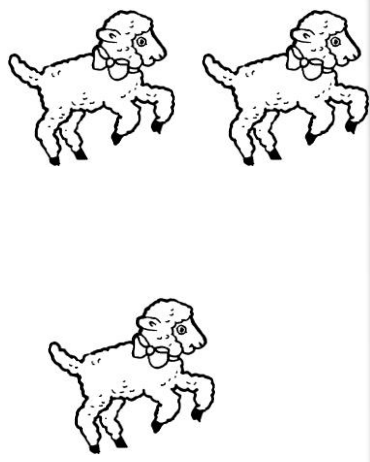

1 3 4 5 2

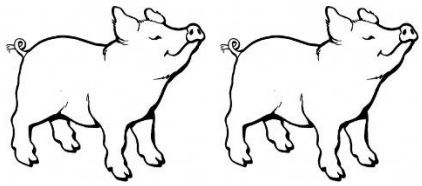

1 3 4 5 2

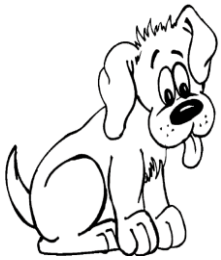

1 3 4 5 2

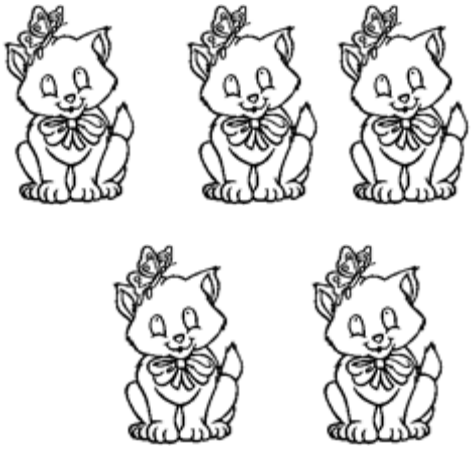

1 3 4 2 5

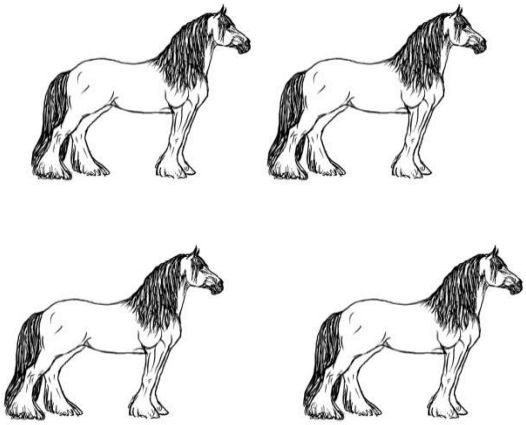

1 3 4 2 5

Cerință:

Încercuiește cifra corespunzătoare numărului de obiecte.

Dată: Nume: